Name : _____ Score : _____

# Symmetry on Letters

Sheet 1

Is the dotted line on each letter a line of symmetry? Write yes or no.

1) 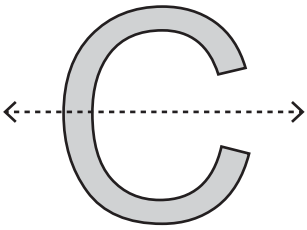

_____

2) 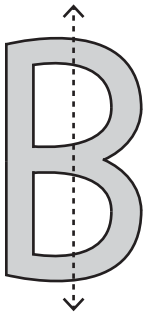

_____

3) 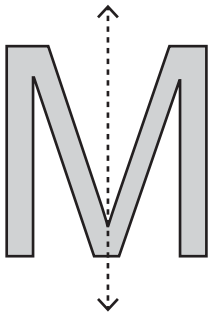

_____

4) 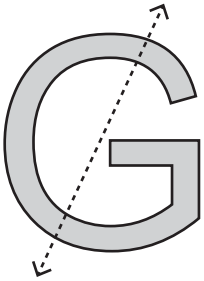

_____

5) 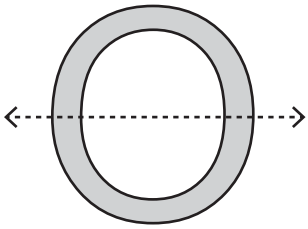

_____

6) 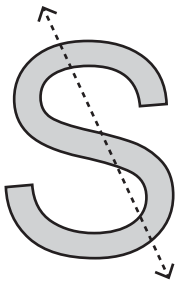

_____

Draw a line of symmetry. (Some letters may have more than one line of symmetry)

1) 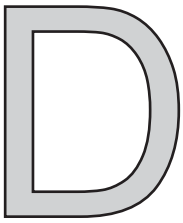

2) 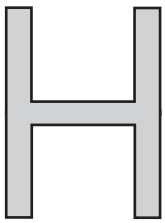

3) 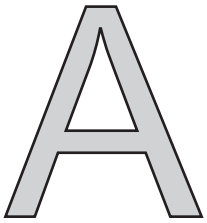

4) 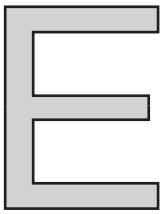

5) 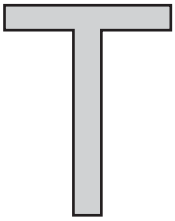

6) 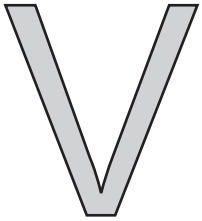

Name : _____ Score : _____

Answer key

# Symmetry on Letters

Sheet 1

Is the dotted line on each letter a line of symmetry? Write yes or no.

1) 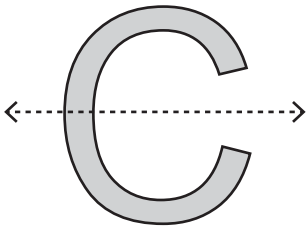

Yes

2) 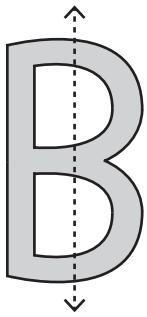

No

3) 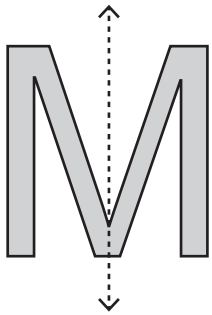

Yes

4) 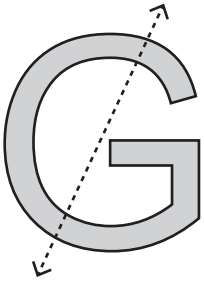

No

5) 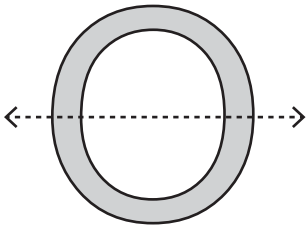

Yes

6) 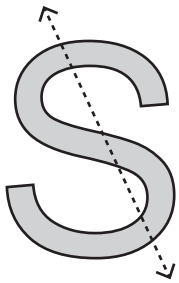

No

Draw a line of symmetry. (Some letters may have more than one line of symmetry)

1) 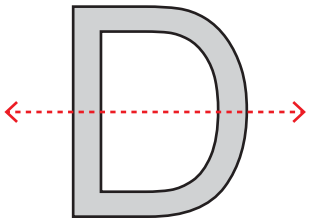

2) 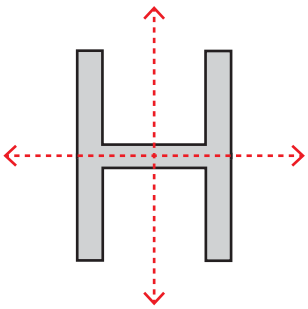

3) 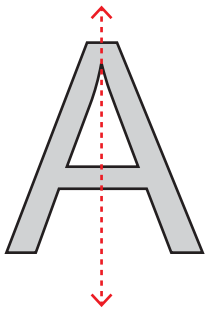

4) 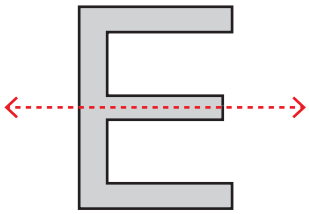

5) 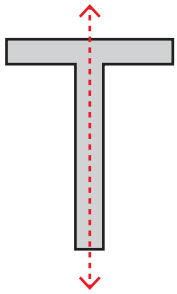

6) 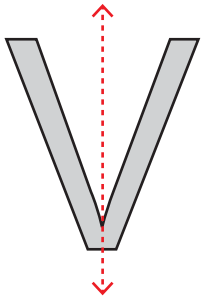